Name: _____

Decimals: Tenths

Write the decimal and the fraction shown by each square.

a.

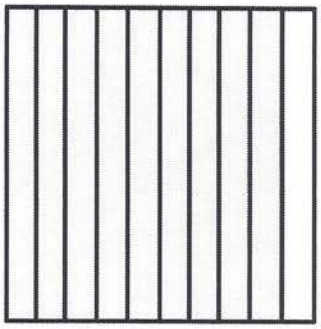

_____

b.

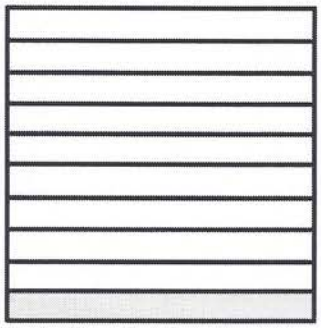

_____

c.

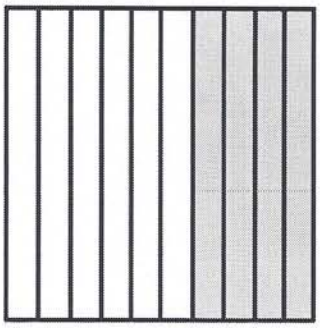

_____

d.

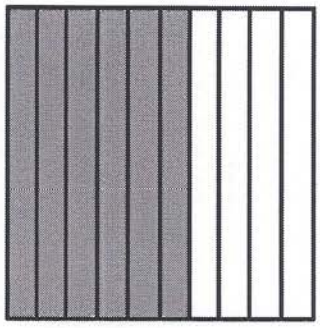

_____

e.

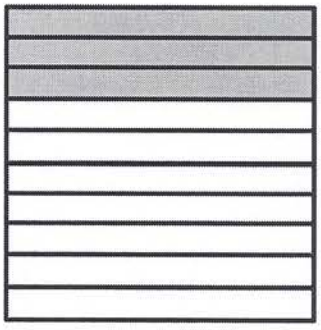

_____

f.

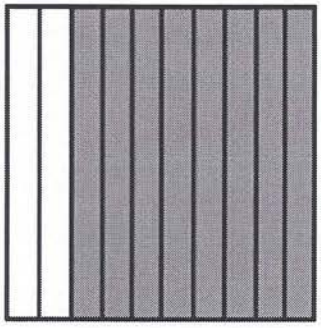

_____

g.

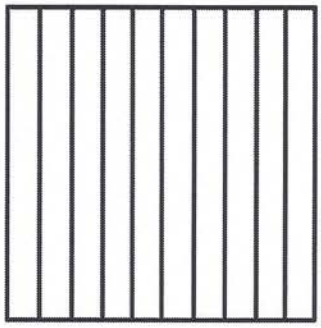

_____

h.

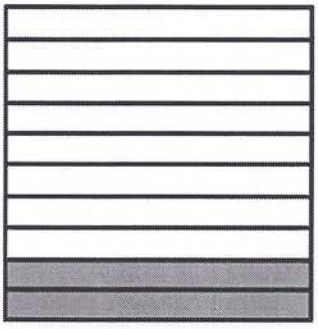

_____

i.

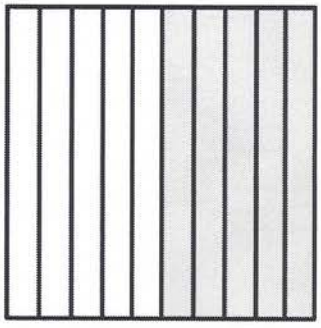

_____

j.

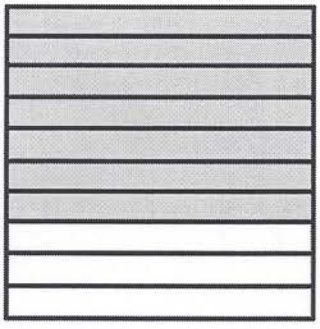

_____

k.

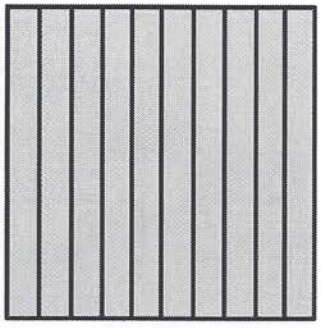

_____

Name: _____

Decimals: Tenths - ANSWER KEY

Write the decimal and the fraction shown by each square.

a.

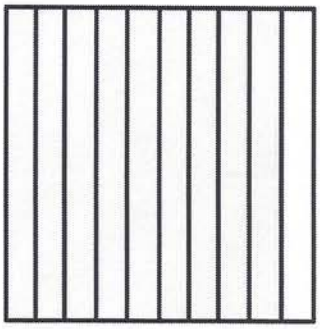

0.9 9/10

b.

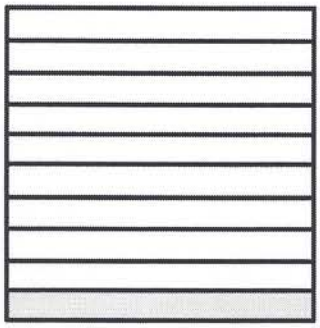

0.1 1/10

c.

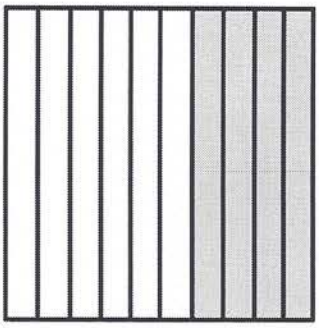

0.4 4/10

d.

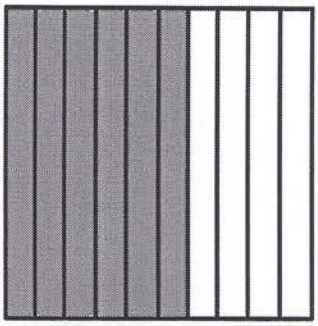

0.6 6/10

e.

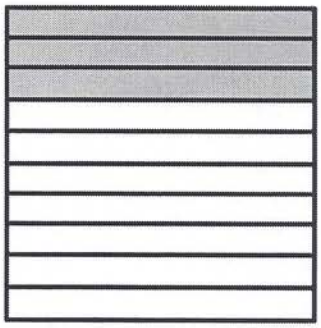

0.3 3/10

f.

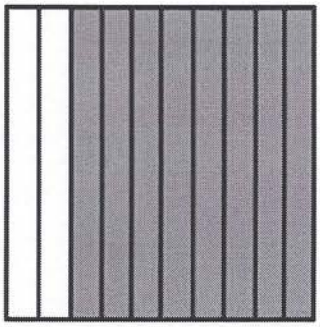

0.8 8/10

g.

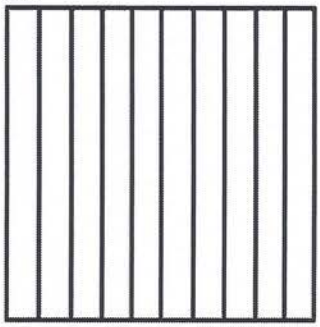

0.0 0/10

h.

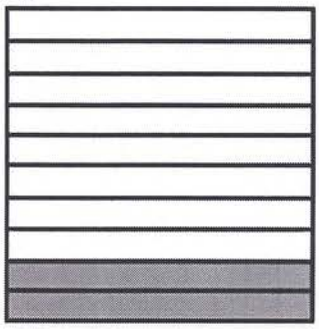

0.2 2/10

i.

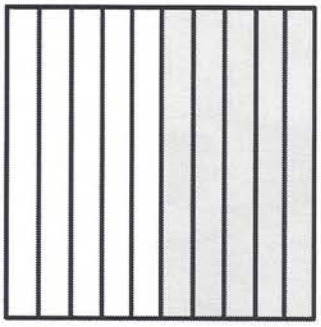

0.5 5/10

j.

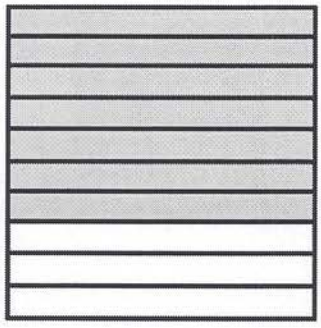

0.7 7/10

k.

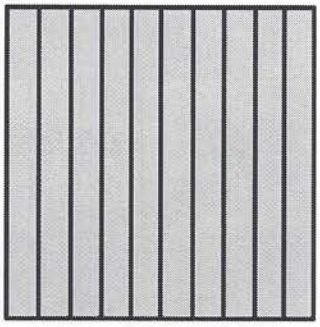

1.0 10/10